Dividing with a Numberline

Name:

Use the numberline to solve each problem. The first is marked for you.

1)

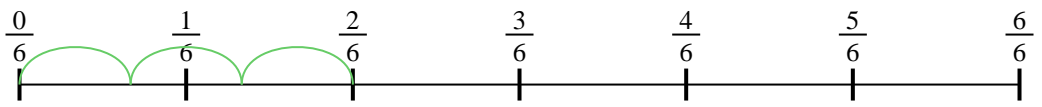

$\frac{2}{6} \div 3$

2)

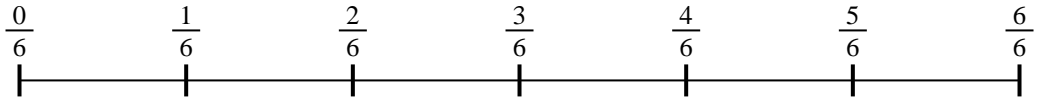

$\frac{2}{6} \div 6$

3)

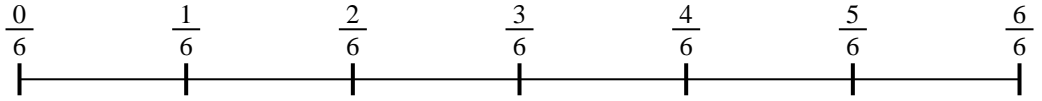

$\frac{3}{6} \div 2$

4)

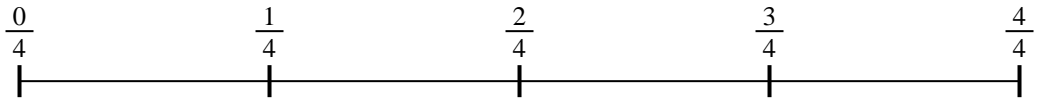

$\frac{2}{4} \div 2$

5)

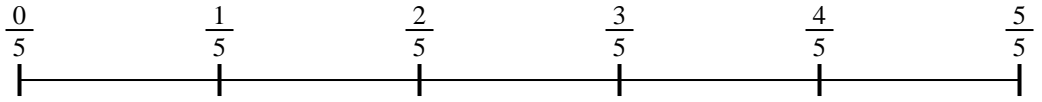

$\frac{3}{5} \div 4$

6)

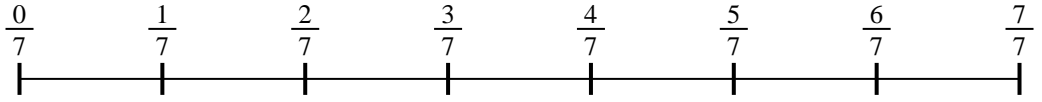

$\frac{6}{7} \div 5$

7)

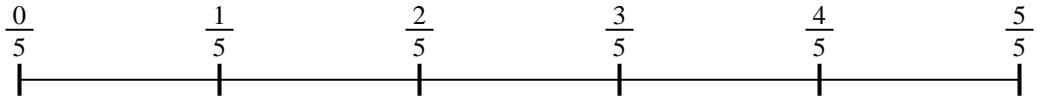

$\frac{4}{5} \div 6$

8)

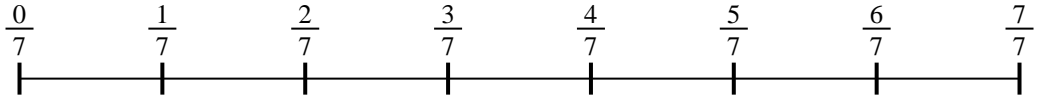

$\frac{5}{7} \div 5$

9)

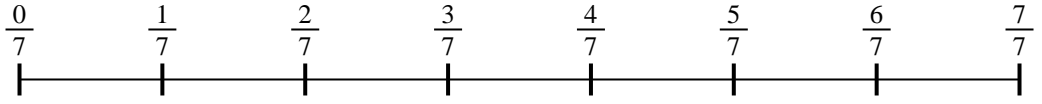

$\frac{3}{7} \div 3$

Answers

1. _____
2. _____
3. _____
4. _____
5. _____
6. _____
7. _____
8. _____
9. _____

1-9	89	78	67	56	44	33	22	11	0

Dividing with a Numberline

Name: **Answer Key**

Use the numberline to solve each problem. The first is marked for you.

1)

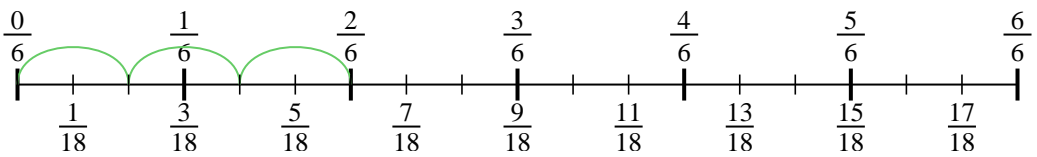

$\frac{2}{6} \div 3$

2)

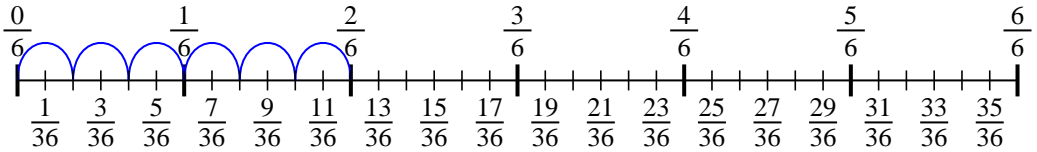

$\frac{2}{6} \div 6$

3)

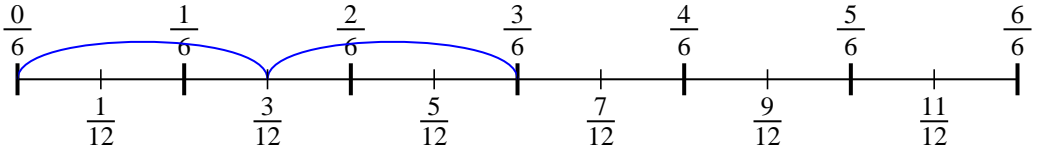

$\frac{3}{6} \div 2$

4)

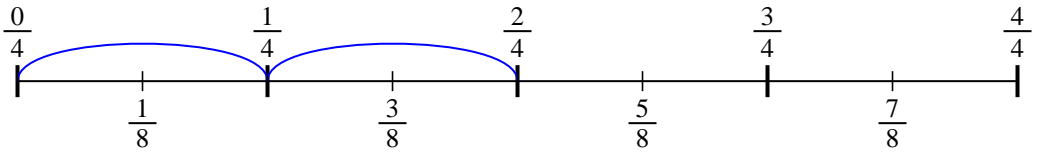

$\frac{2}{4} \div 2$

5)

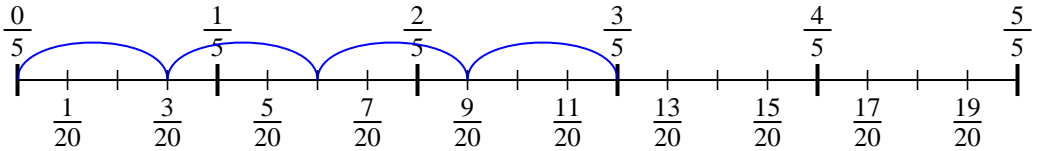

$\frac{3}{5} \div 4$

6)

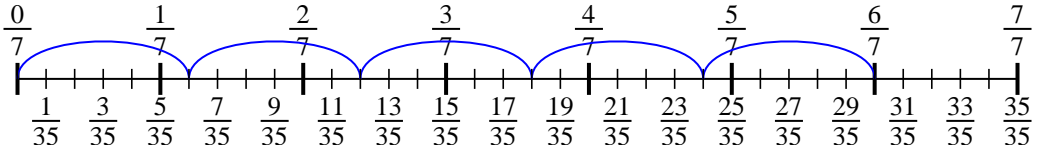

$\frac{6}{7} \div 5$

7)

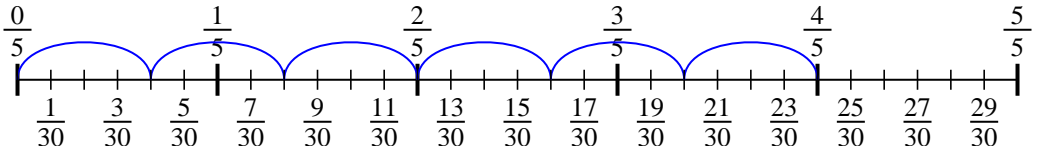

$\frac{4}{5} \div 6$

8)

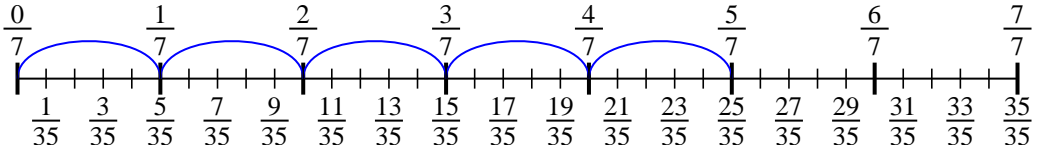

$\frac{5}{7} \div 5$

9)

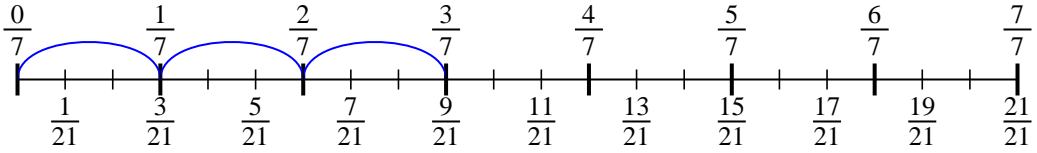

$\frac{3}{7} \div 3$

Answers

1. $\frac{2}{18}$
2. $\frac{2}{36}$
3. $\frac{3}{12}$
4. $\frac{2}{8}$
5. $\frac{3}{20}$
6. $\frac{6}{35}$
7. $\frac{4}{30}$
8. $\frac{5}{35}$
9. $\frac{3}{21}$

1-9	89	78	67	56	44	33	22	11	0

Dividing with a Numberline

Name:

Use the numberline to solve each problem. The first is marked for you.

$^{3}/_{12}$	$^{2}/_{8}$	$^{6}/_{35}$	$^{5}/_{35}$
$^{3}/_{21}$	$^{3}/_{20}$	$^{2}/_{18}$	$^{2}/_{36}$
$^{4}/_{30}$			

1)

2)

3)

4)

5)

6)

7)

8)

9)

Answers

1. _____
2. _____
3. _____
4. _____
5. _____
6. _____
7. _____
8. _____
9. _____

1-9	89	78	67	56	44	33	22	11	0